Easter Math Puzzle

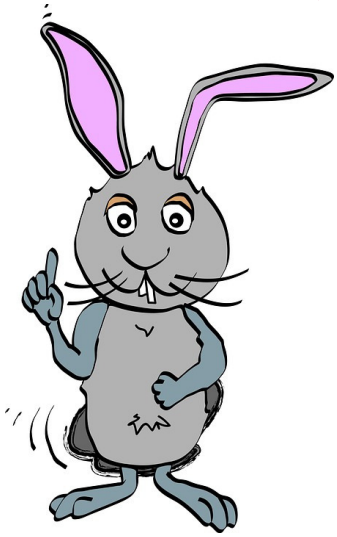

Can you solve this puzzle? Seek adult's help if necessary.

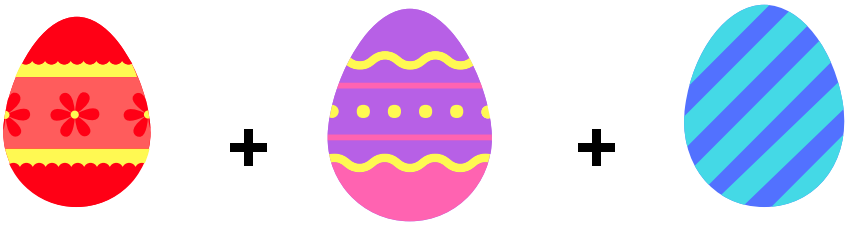

= 40

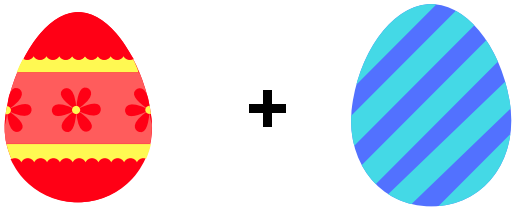

= 30

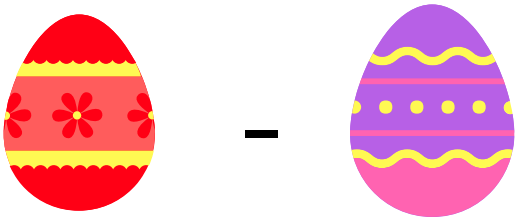

= 10

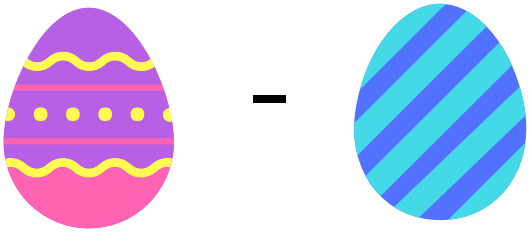

= ?

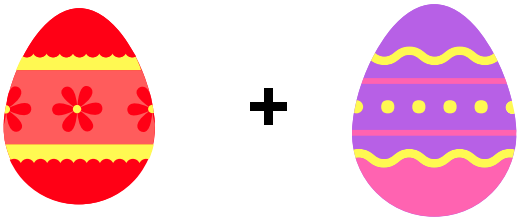

= ?

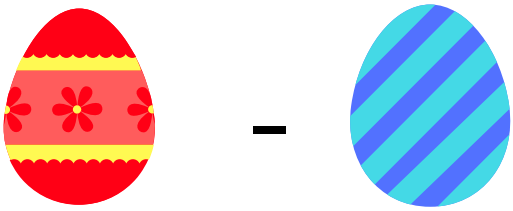

= ?

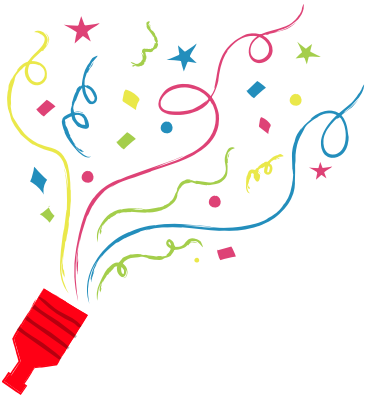

© 2018 https://themumeducates.com All rights reserved