Year 3 Maths and English Book Sample

10 MINUTES DAILY EXERCISE.

7 WEEKS OF WORKSHEETS

THE MUM EDUCATES

Name _____

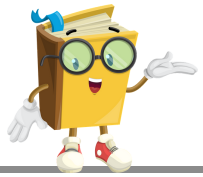

Week 2

Thursday

Spelling

Read the sentences and circle the correct word.

1.

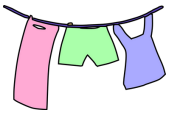

The wind _____ all the clothes.

blew blue

2.

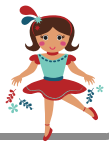

I am _____ years old.

ate eight

Grammar

Write the correct prefix at the start of each word.

_____cover

_____comfort

_____patient

_____true

Mental Math

How many grams (g) in a kilogram (kg)?

_____

How many millilitres (ml) in a litre (l)?

_____

2000g is the same as _____ kg.

Half a litre is the same as _____ml.

Problem Solving

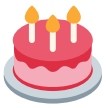

On Monday, a bakery makes 356 cakes. 51 are sold on Tuesday, 98 on Wednesday and 120 on Thursday. How many cakes are left?

_____

_____

Pattern

Carry on the sequence:

8, 16, 24, _____, _____, _____

88, 78, 68, _____, _____, _____

2, 102, 202, _____, _____, _____

Numbers

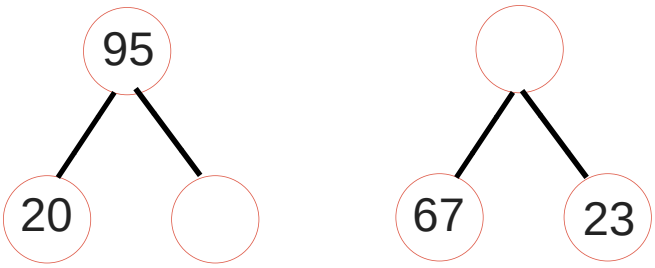

Complete the part-whole models.

How did I do in the test?

☆ ☆ ☆ ☆ ☆

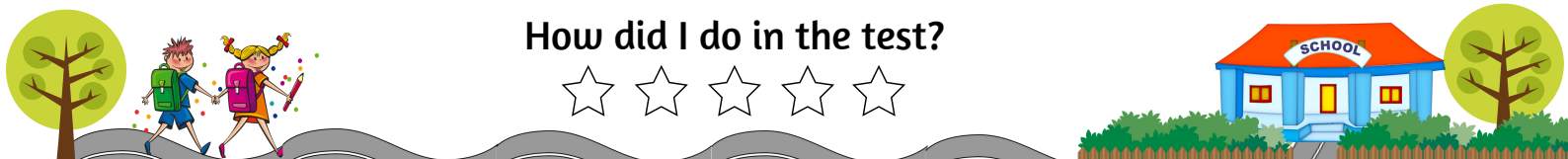

Name _____

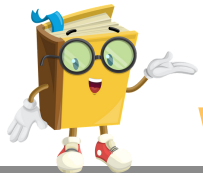

Week 4
Wednesday

Spelling

Circle the correct spelling.

expression exprestion expresion

Invension invention invenssion

musiction musicsion musician

Grammar

Change the underlined word or words to a pronoun and rewrite the sentences.

1. Alia is driving the car.

_____

2. John and Paul are best friends.

_____

Mental Math

1 day = _____ hours

Half day = _____ hours

_____ days = 72 hours

2 days = _____ hours

_____ days = 60 hours

Reasoning

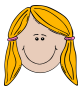

Ava and Tom had a race. It took Ava 3 and a half minutes to complete the race. It took Tom 3 minutes and 15 seconds.

Ava

I won because I got a higher time.

Is Ava correct? Explain your answer.

_____

_____

Time

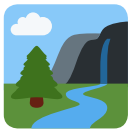

Kinza and her family went to the park. It took them 1 ¼ hour to reach the park. If they left the home at 9: 00 AM, what time did they arrive at the park?

_____

Money

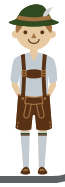

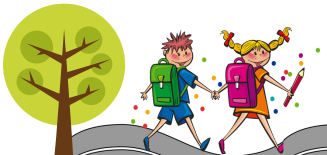

Sam buys three packets of biscuits.
One packet costs 25p, whereas the other two packets cost 50p each.
He pays with a £5 note.

How much change will he receive?

_____

How did I do in the test?

☆ ☆ ☆ ☆ ☆

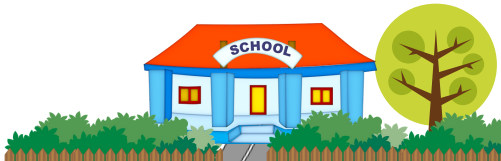

Name _____

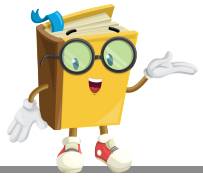

Week 5

Friday

Spelling

Circle the correct spelling.

veyn vighn vein

weyt weight weit

obey obigh obei

Grammar

Underline the fronted adverbials in the sentences below.

Suddenly, a red car sped recklessly around the race track.

Surprisingly, Ben had not practised at all before performing his drama.

Measurement

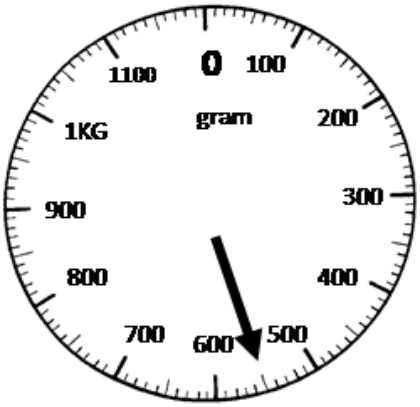

Read the scale and write the answer in grams.

_____g

Multiplication

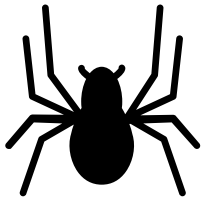

1 spider had _____ legs.

6 spiders have _____ legs.

8 spiders have _____ legs.

10 spiders have _____ legs.

12 spiders have _____ legs.

Length

Mrs Jane measured the height of four children in her class.
Order the children according to their height in descending order.

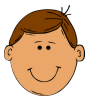

Tim
109 cm

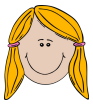

Jane
1 m 5 cm

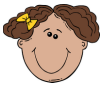

Ava
135 cm

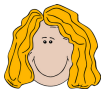

Kim
1m 60 mm

_____

_____

Calculation

Match each calculation to the correct answer.

9 x 8	45
28 ÷ 2	66
double of 33	72
half of 90	14

How did I do in the test?

☆ ☆ ☆ ☆ ☆

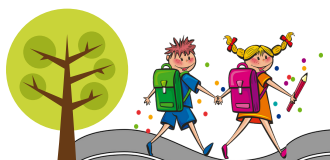

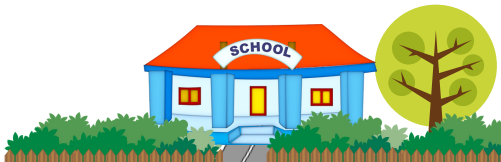

BUY FULL BOOK NOW

https://themumeducates.com/shop

10 MINUTES DAILY EXERCISE.

7 WEEKS OF WORKSHEETS

over 480 questions

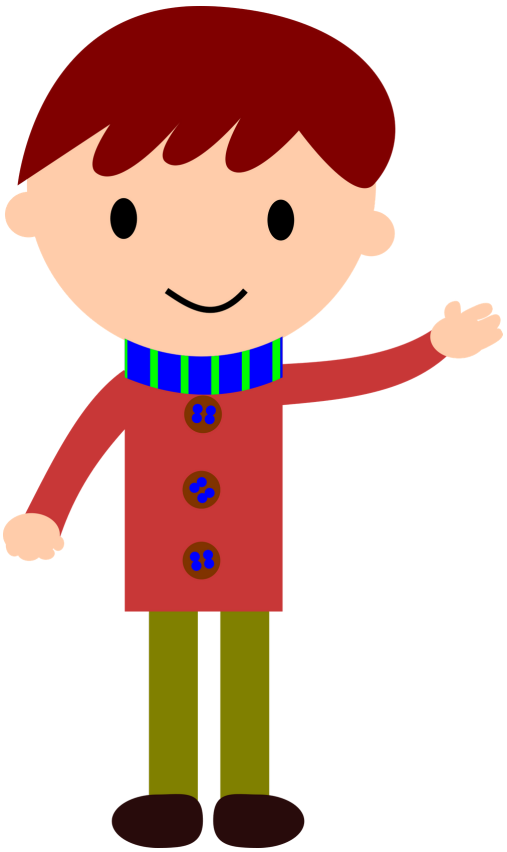

© The Mum Educates 2018