© The Mum Educates https://themumeducates.com/

Grammar and punctuation

1. Add the correct verb to the sentences below.

- The cakes _____ delicious. (**was/were**)
- Ben and Sam _____ to gym every day. (**go/goes**)
- My mum _____ my sister to the school. (**take/takes**)

2. Circle the determiners in the sentences below.

- We went to the restaurant and had a great time!
- Sara likes that dress in the shopping centre.

Arithmetic

1. 276 + 100 =
2. 510 - 289 =
3. 42 x 2 =
4. 80 ÷ 2 =
5. $\frac{2}{5} + \frac{3}{5} =$

Spelling

Find the meaning, write synonym and make sentence of each given word.

- permission
- admission
- expansion

Reasoning

1.

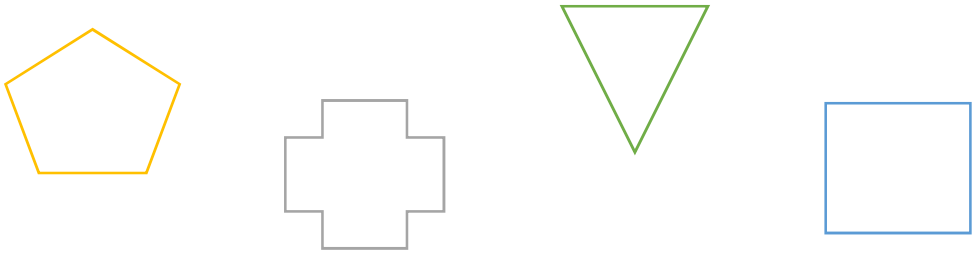

Circle the shapes that have parallel lines and cross the shapes that have perpendicular lines.

2.

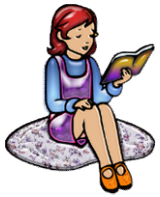

Sara read a book with 315 pages in one week. She read equal amount of pages each day. How many pages does she read every day?

3. Which animal is the heaviest? Circle your answer.

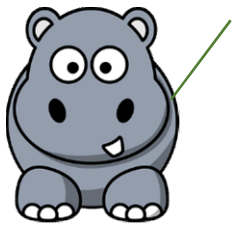

1406 g

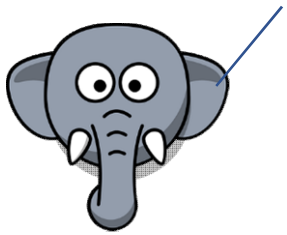

14.6 kg