Addition to 15

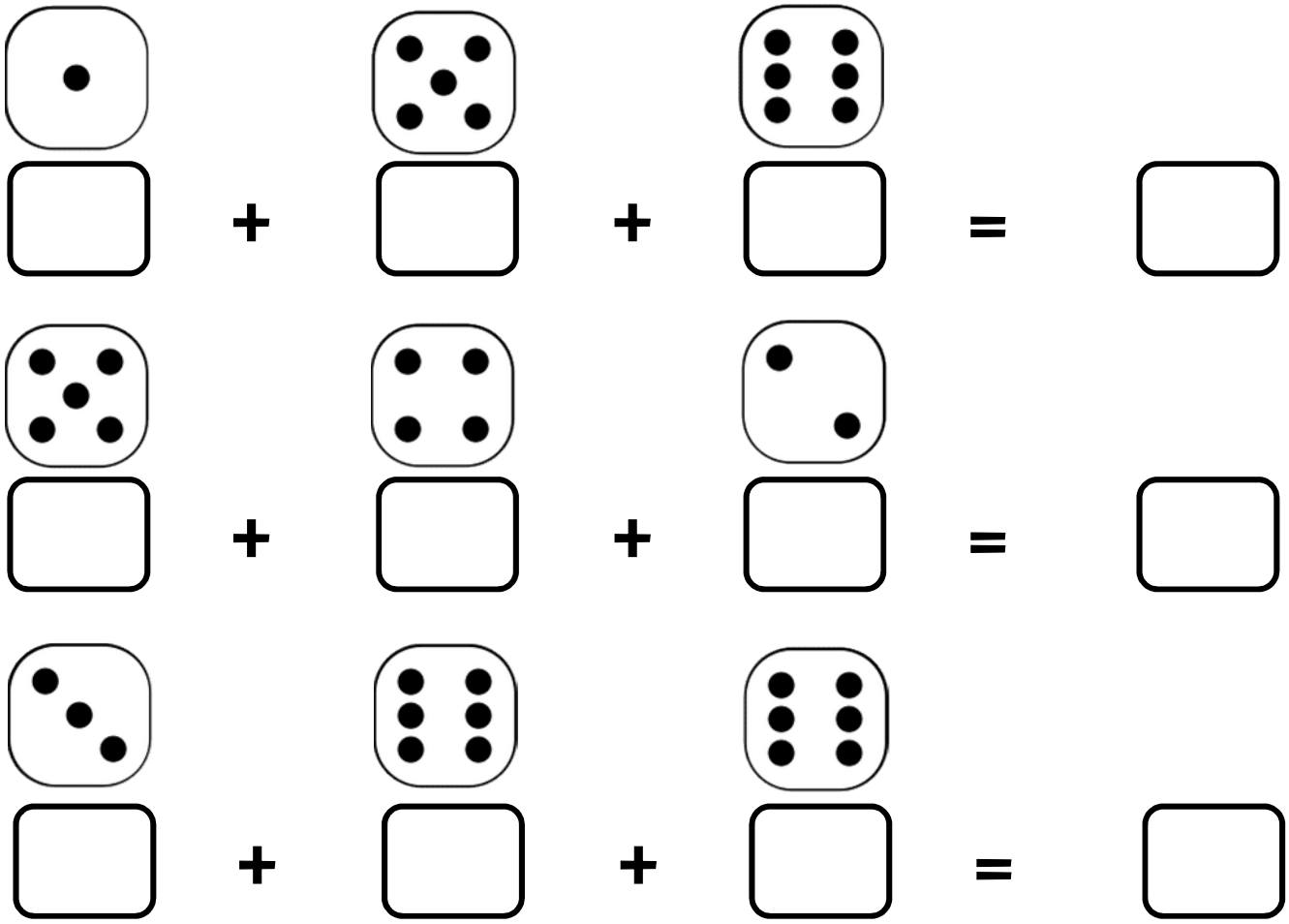

Find 3 ways to do this.

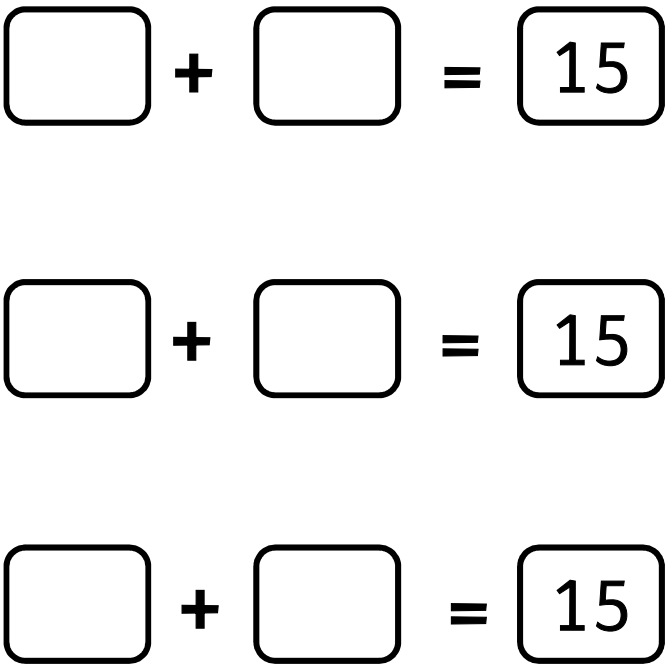

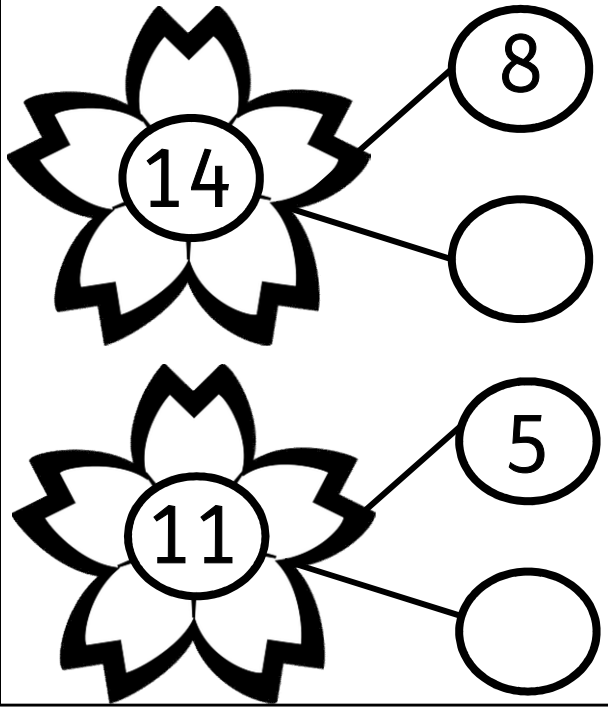

Can you complete these part-whole diagrams?

© The Mum Educates