Place Value Puzzles

Place value

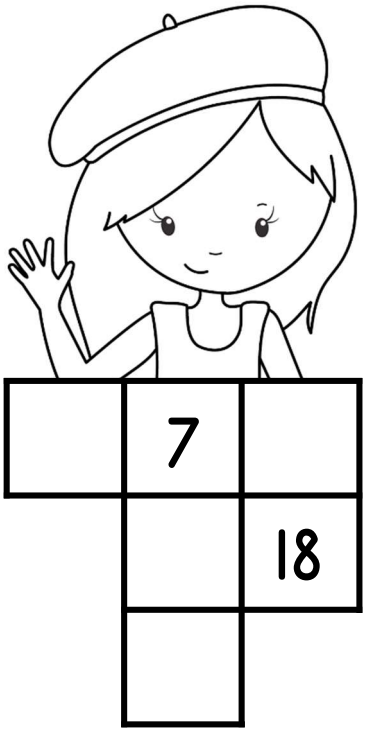

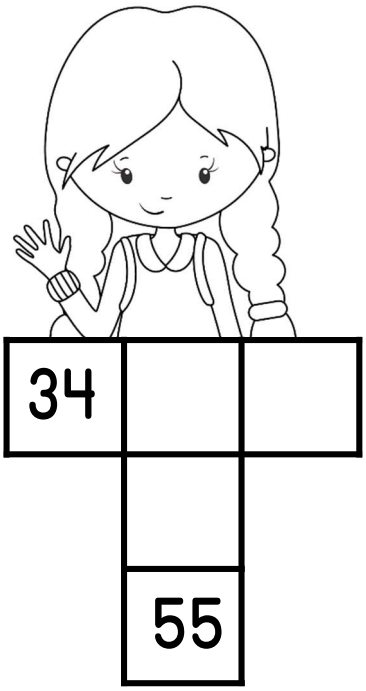

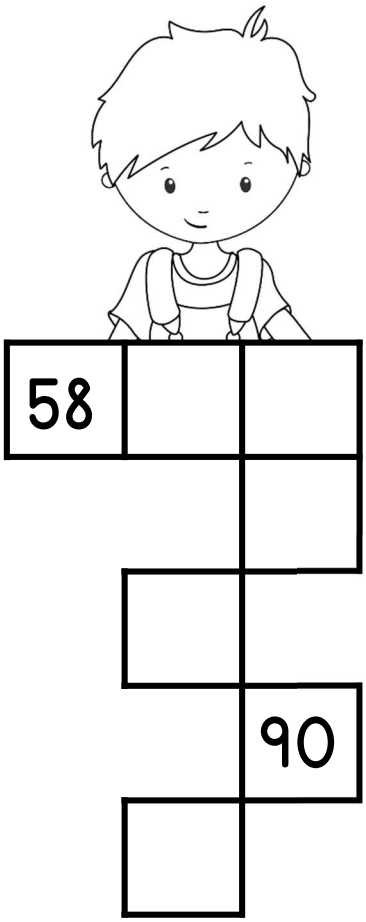

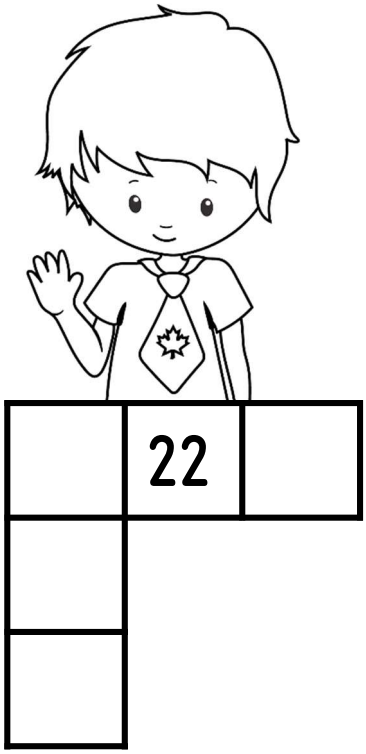

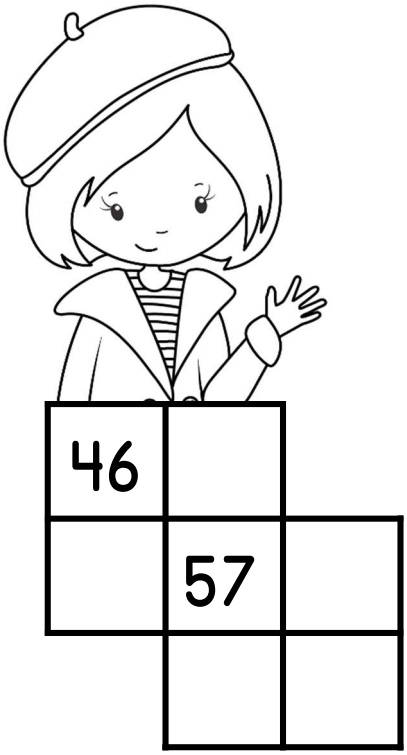

Directions: The below puzzles are all part of 100 square.
Can you fill in the missing numbers?

The MumEducates