100 Square Puzzle

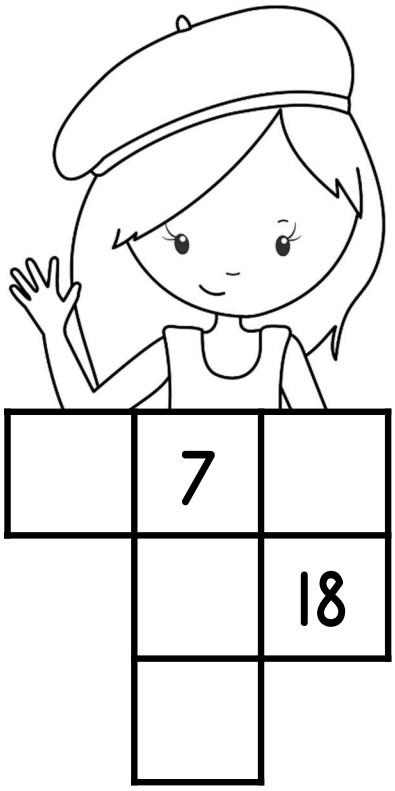

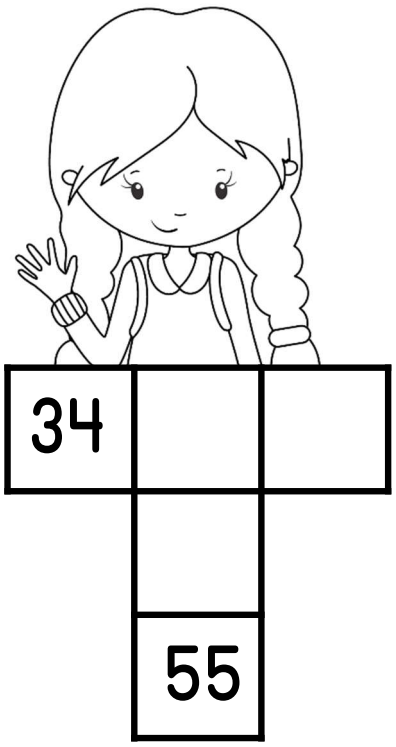

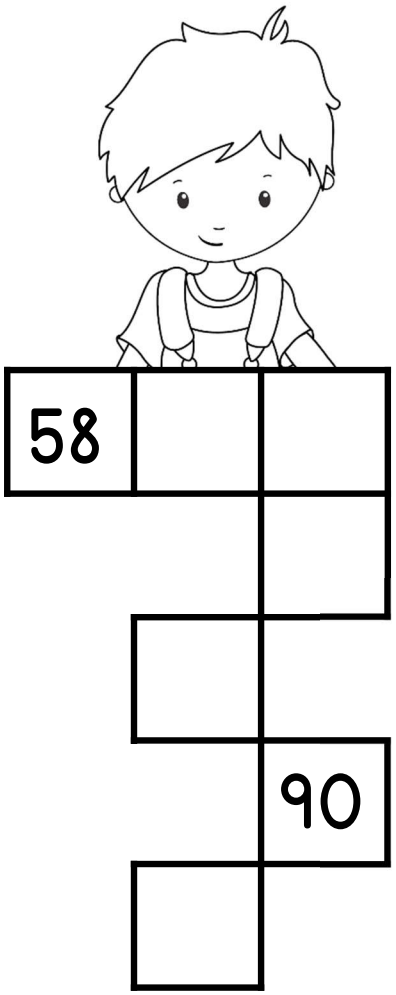

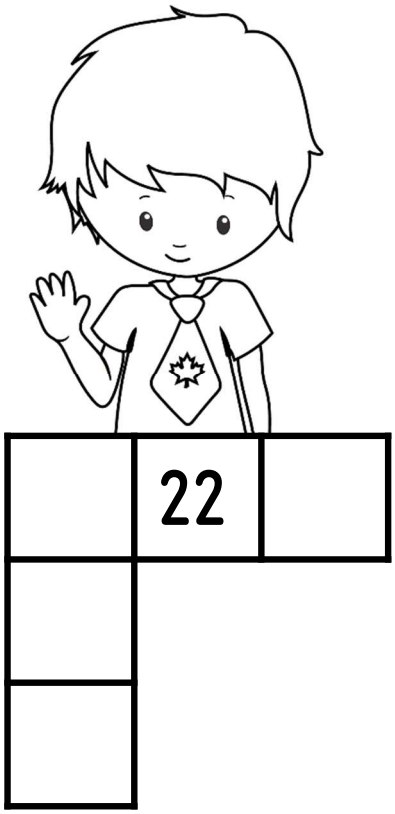

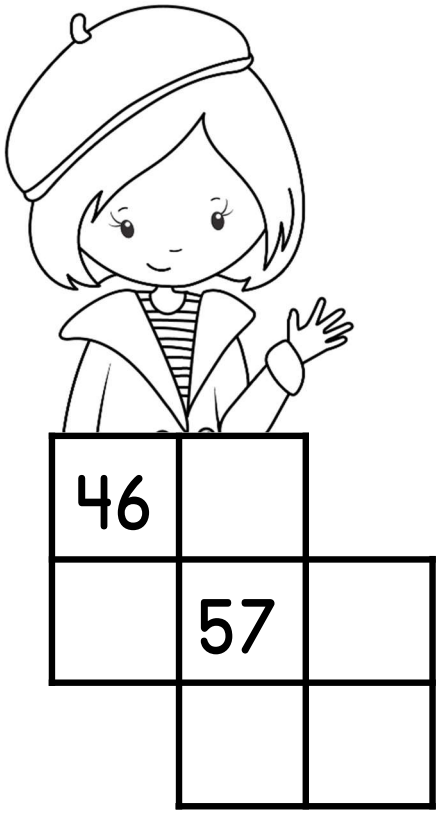

Directions: The below puzzles are all part of 100 square.
Can you fill in the missing numbers?