Number Bonds to 10 - Ten Frames

Use the ten frame to complete the number bonds.

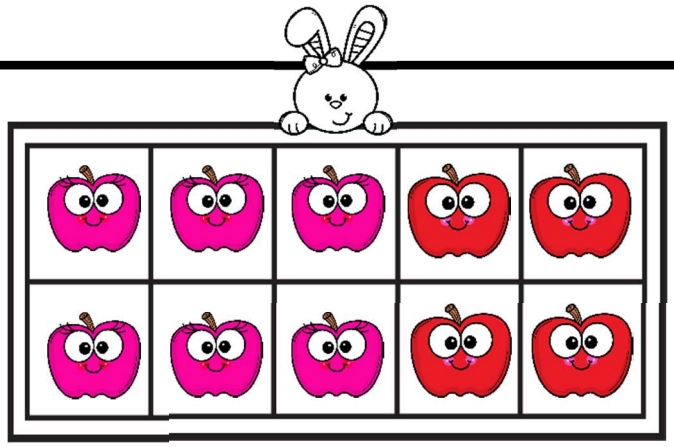

_____ + _____ = 10

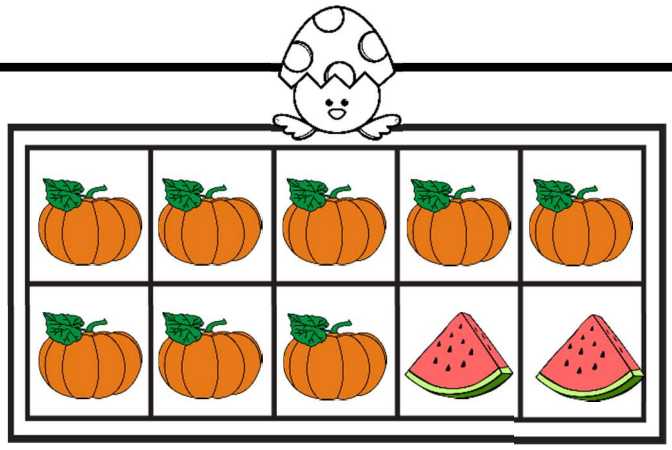

_____ + _____ = 10

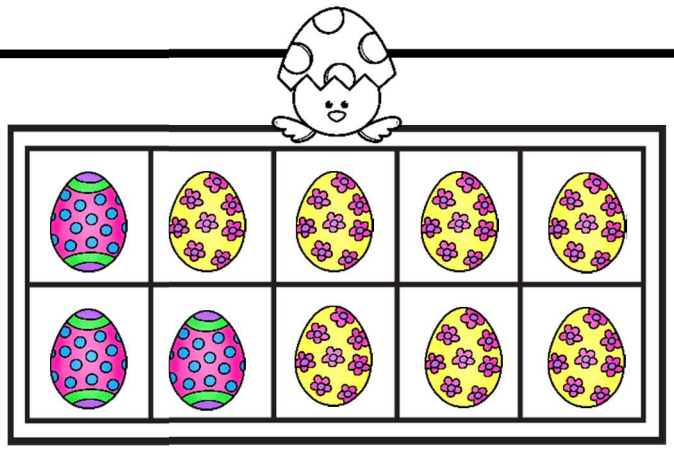

_____ + _____ = 10

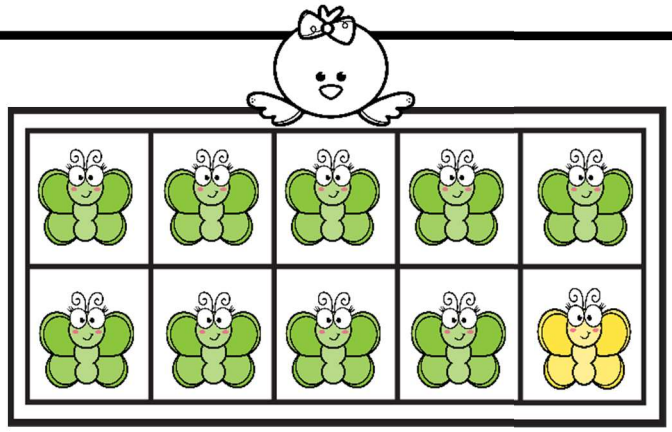

_____ + _____ = 10

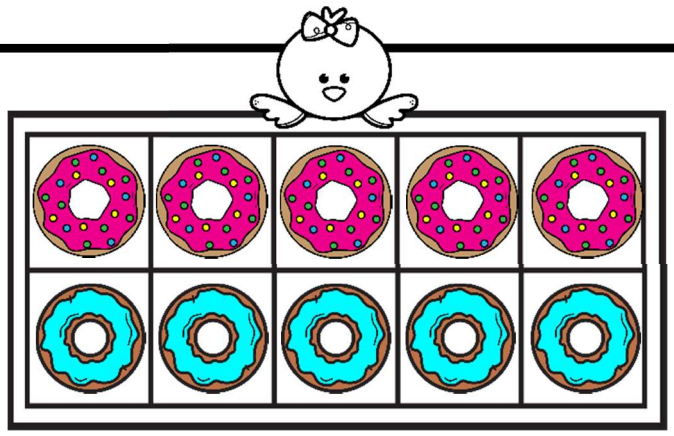

_____ + _____ = 10

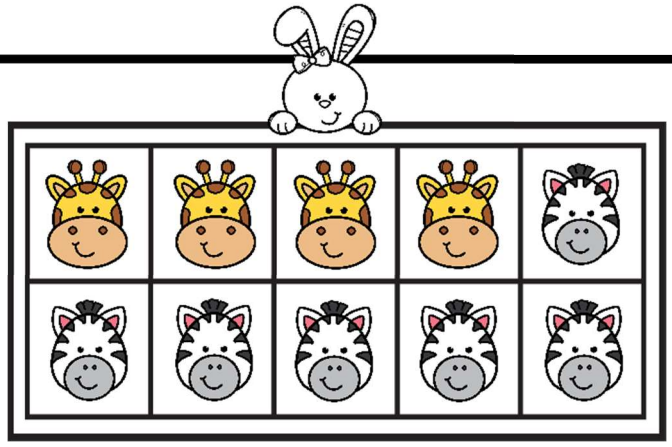

_____ + _____ = 10

The MumEducates